# Calculate angles

White Rose MATHS

**1** What is the sum of the angles shown in each diagram?

Circle your answer and give a reason.

**a)**

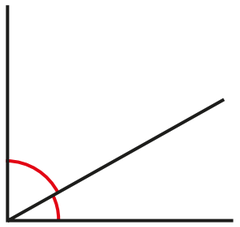

**90°** **180°** **360°**

**b)**

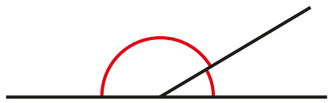

**90°** **180°** **360°**

**c)**

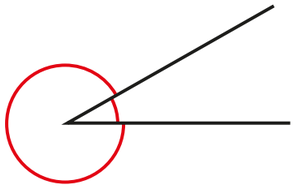

**90°** **180°** **360°**

**2**

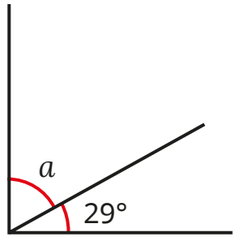

Work out the size of angle $a$.

$a$ = ____ °

**3** Work out the sizes of the unknown angles.

**a)**

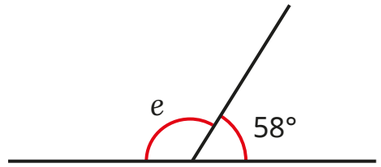


$e$ = ____ °

**b)**

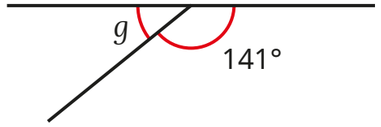


$g$ = ____ °

**c)**

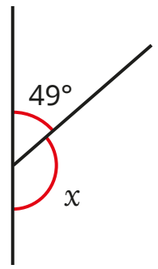


$x$ = ____ °

**d)**

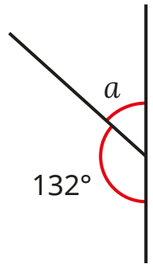


$a$ = ____ °

**e)**

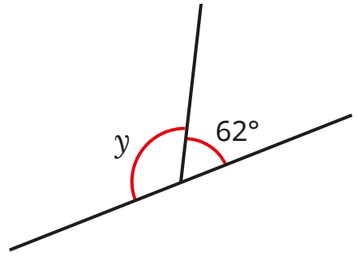


$y$ = ____ °

**f)**

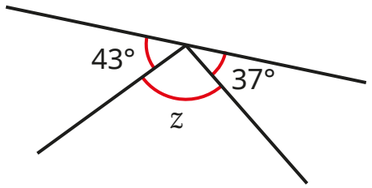


$z$ = ____ °

© White Rose Education 2022

**4** Work out the sizes of the unknown angles.

**a)**

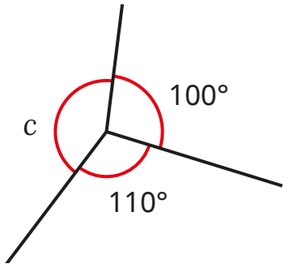


$c$ = ☐ °

**c)**

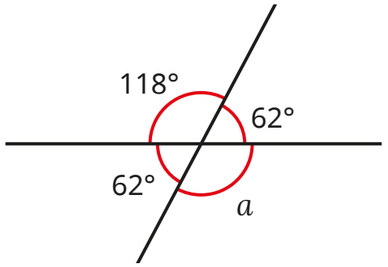


$a$ = ☐ °

**b)**

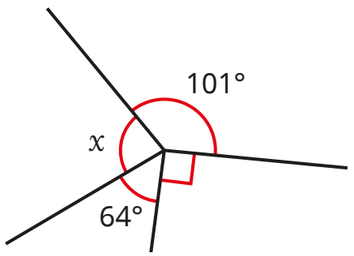


$x$ = ☐ °

**d)**

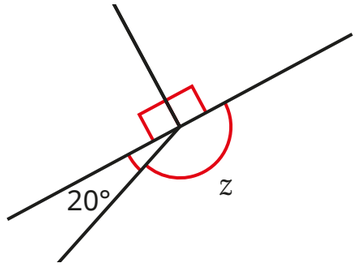


$z$ = ☐ °

**5**

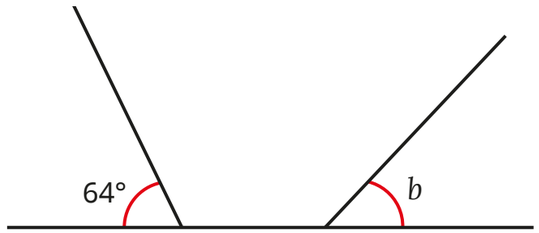


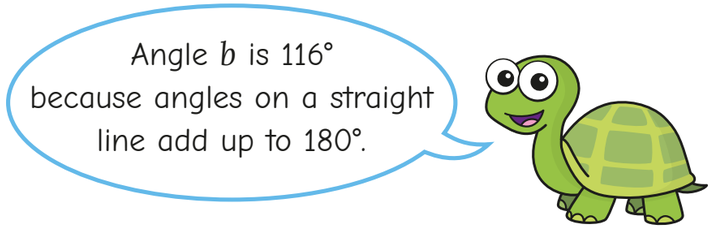


Do you agree with Tiny? _____

Explain your answer.

**6** Use the information to work out the sizes of the unknown angles.

**a)**

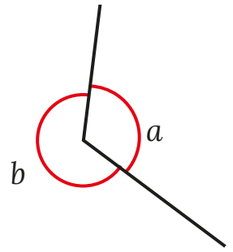

Angle $a$ is half the size of angle $b$.

$a$ = ☐ °

$b$ = ☐ °

**b)**

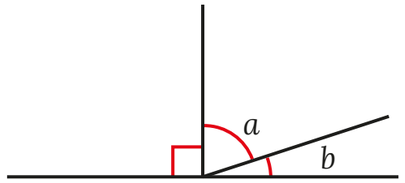

Angle $a$ is four times the size of angle $b$.

$a$ = ☐ °

$b$ = ☐ °

**7**

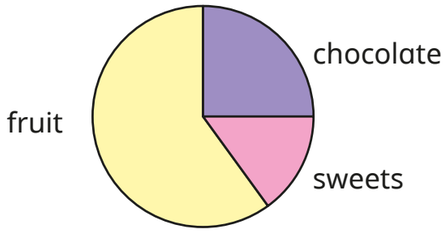

The pie chart shows some children's favourite snacks.

- A quarter of the children said chocolate was their favourite snack.
- Five times as many children voted for fruit as voted for sweets.

Work out the size of the angle for each sector in the pie chart.

chocolate ☐ °  sweets ☐ °  fruit ☐ °

© White Rose Education 2022

White Rose MATHS