Draw shapes accurately

1

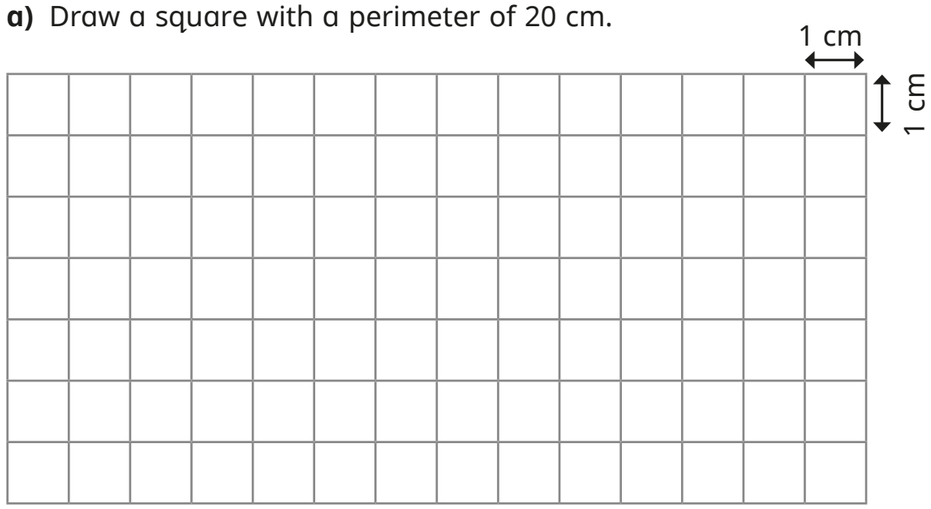

a) Draw a square with a perimeter of 20 cm.

b)

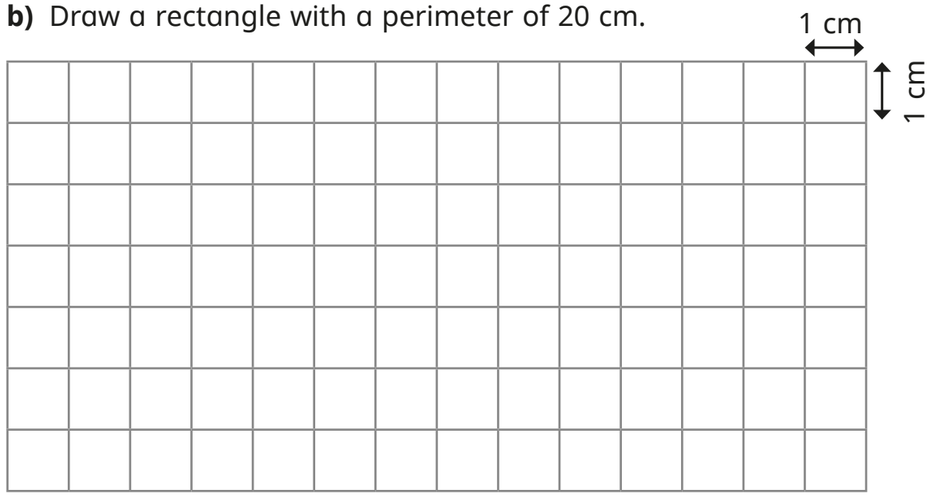

Draw a rectangle with a perimeter of 20 cm.

Talk about your method with a partner.

2 Draw the diagrams accurately.

a)

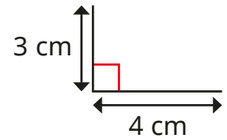

b)

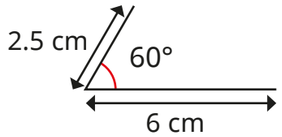

c)

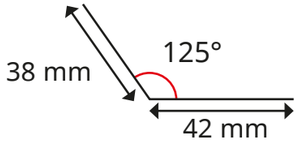

© White Rose Education 2022

3

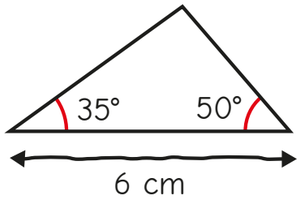

Aisha draws a triangle.

Make an accurate drawing of Aisha's triangle.

4

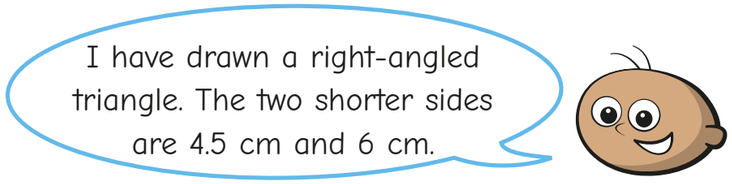

a) Make an accurate drawing of Tommy's triangle.

b) Use your drawing to find the length of the longest side. _____ cm

5 Draw the triangle accurately.

a)

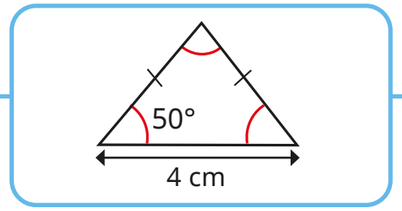

b) Measure the vertical height of the triangle. _____ cm

c) Work out the area of the triangle.

_____ cm^2

6

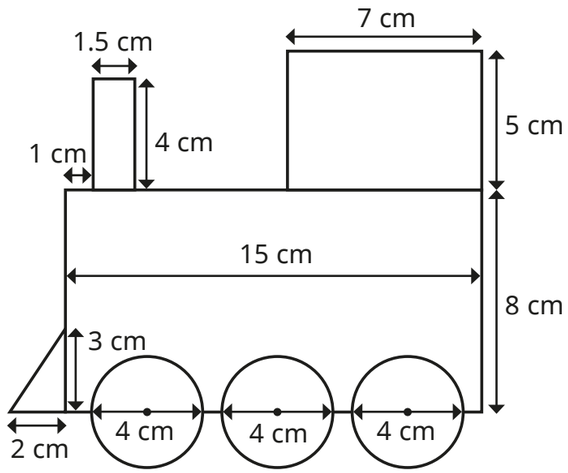

Here is a technical drawing of a toy train.

Make an accurate drawing of the toy train on a sheet of squared paper.

© White Rose Education 2022