MEASURE MASS

White Rose MATHS

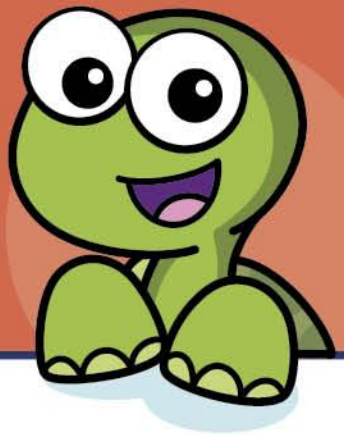

Get ready

Here is your starter.

1)

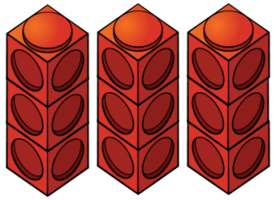

How many cubes?

2) Complete using either **heavier** or **lighter**.

A car is _____ than a football.

3)

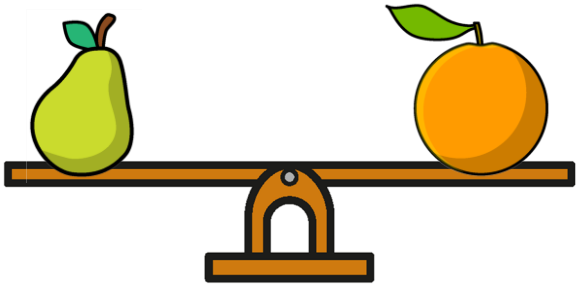

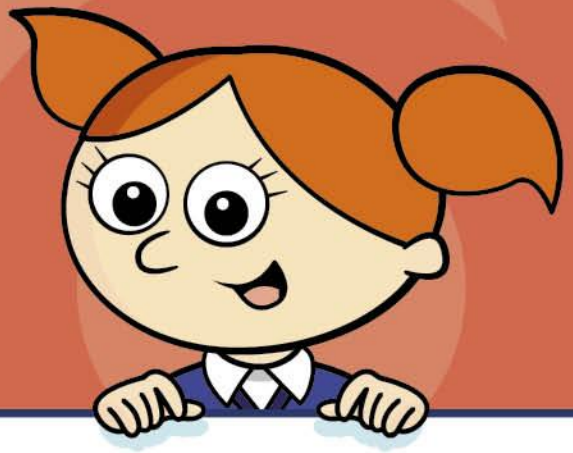

The mass of the pear is _____ the mass of the orange.

Let’s learn

Get ready for today’s new learning.

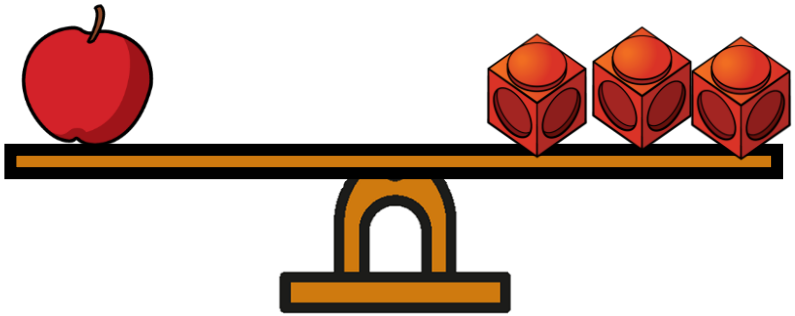

The mass of the apple is 3 cubes.

What is the mass of the orange?

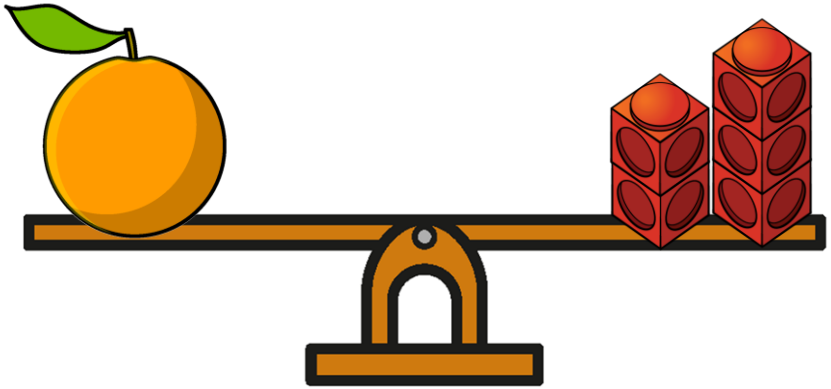

The mass of the orange is ☐ cubes.

Have a think

What is the mass of the bottle?

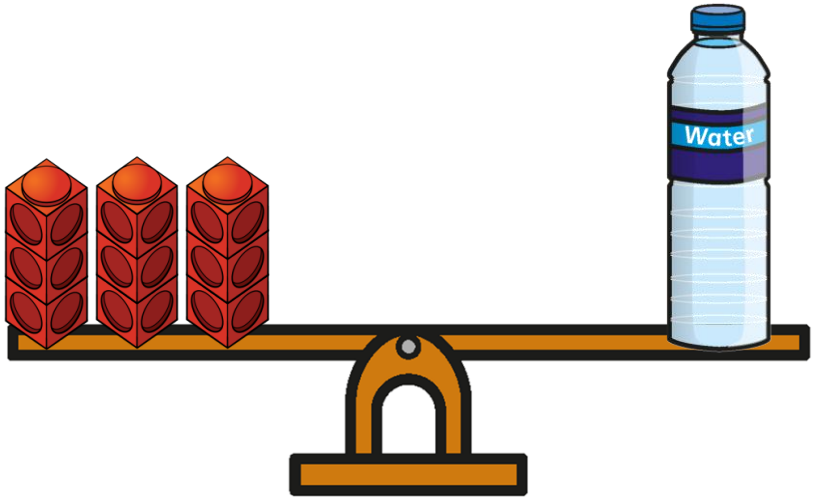

The mass of the bottle is ☐ cubes.

Have a think

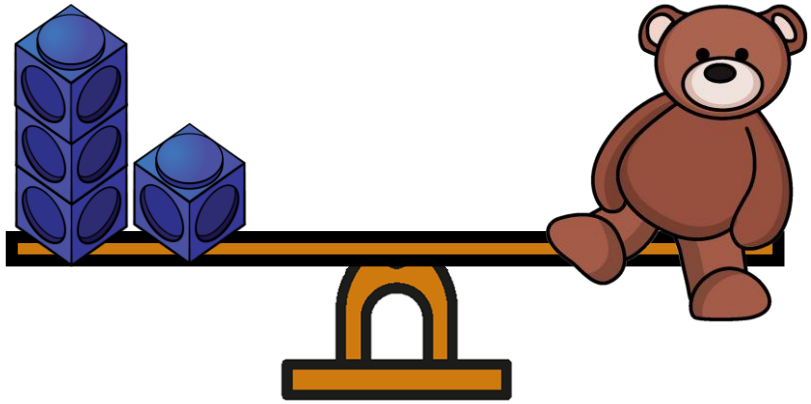

The teddy bear is heavier than 3 cubes, but lighter than 5 cubes.

What could the mass of the teddy bear be?

4 cubes 6 cubes